Wizard Test Maker

AP PHYSICS B & C

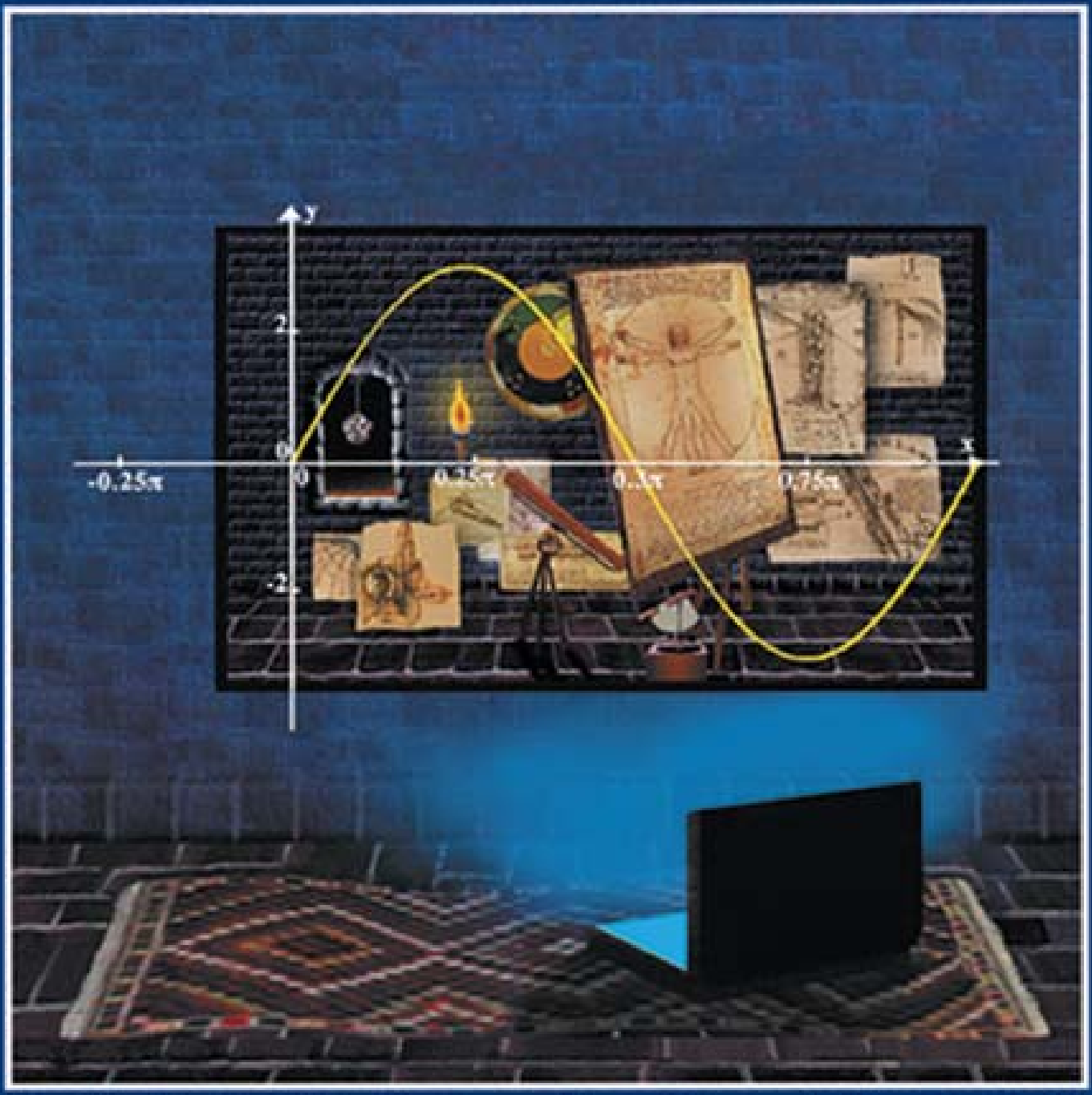

QUESTION CATALOGUE

"SP" is a registered trademark of the College Entrance Examinations Board, which is not affiliated with this book.

eduware

AP Physics B/C

Question Catalogue Contents

I. NEWTONIAN MECHANICS

A. Kinematics

1. One-Dimensional Motion
   - a. Graphs of motion 1
   - b. Questions without graphs 4
   - c. One-Dimensional motion with calculus [C] 7
2. Two-Dimensional Motion
   - a. Projectile motion 9
   - b. Other 2d questions 13
   - c. Two-Dimensional motion with calculus [C] 14
3. Part Two Questions
   - a. Free Response Questions 15
   - b. Free Response Questions [C] 17

B. Newton's Laws

1. Static Equilibrium (First Law)
   - a. Tension in a string 18
   - b. Inclined planes 20
   - c. Other statics problems 21
2. Dynamics (Second Law)
   - a. One - dimensional dynamics 22
   - b. Dynamics on an inclined plane 24
   - c. Other dynamics problems 26
3. Multiple Body Systems (Third Law)
   - a. Action-reaction pairs 29
4. Friction
   - a. Static friction 31
   - b. Kinetic friction 33
5. Part Two Questions
   - a. Free Response Questions 35
   - b. Free Response Questions [C} 42

C. Work, Energy, and Power

1. Work and Kinetic Energy
   - a. $W = F \cdot d$ 44
   - b. Work-energy theorem 46
   - c. Work and energy with calculus [C] 32
2. Potential Energy
   - a. Gravitational 50
   - b. Stored in a spring 51
3. Conservation of Energy
   - a. Kinetic and potential energy 52
   - b. Work done against friction 55
4. Power
   - a. $P = W/t$ 56
   - b. $P = F \cdot v$ 57
   - c. Power with calculus [C] 58

5. Part Two Questions
a. Free Response Questions 59
b. Free Response Questions [C] 62

D. Linear Momentum
1. Impulse
a. J = Ft 63
b. Impulse equals change in momentum 64
2. One-Dimension
a. Elastic collisions 66
b. Inelastic collisions 67
3. Two-Dimensions
a. Elastic collisions 70
b. Inelastic collisions 71
4. Free Response Questions
a. Free Response Questions 72
b. Free Response Questions [C] 76
5. Center Of Mass [C]
a. Center of mass 77

E. Circular Motion and Rotations
1. Uniform Circular Motion
a. Centripetal acceleration 79
b. Centripetal forces 81
c. Tangential quantities 83
2. Rotational Statics
a. Torque 85
3. Rotational Kinematics and Dynamics [C]
a. Rotational motion 90
c. Work, energy and power 92
4. Angular Momentum and its Conservation [C]
a. Angular momentum 94
b. Conservation of angular momentum 96
5. Free Response Questions
a. Free Response Questions 98
b. Free Response Questions [C] 101

F. Oscillations and Gravitation
1.Period of a Simple Harmonic Oscillator
a. Mass on a spring 104
b. Pendulum 106
2. Forces and Energies
a. Spring constant 108
b. Mass on a spring 109
c. Pendulum 112
d. Instantaneous Velocity & Acceleration in SHM [C] 113
3. Gravitation
a. Gravitational force 114
b. Circular orbits 117
c. Circular orbits [C] 119
4. Free Response Questions
a. Free Response Questions 120
b. Free Response Questions [C] 123

II. FLUID MECHANICS AND THERMAL PHYSICS [B]

A. Fluid Mechanics

1. Hydrostatic Pressure
   - a. Hydrostatic Pressure 125
2. Buoyancy
   - a. Magnitude of buoyant force 127
3. Fluid Flow Continuity
   - a. Change in velocity 130
4. Free Response Questions
   - a. Free Response Questions 133

B. Temperature and Heat

1. Mechanical Equivalent of Heat
   - a. Conversions 136
2. Specific and Latent Heat
   - a. Specific heat capacity 138
   - b. Latent heat of transformation 140
3. Thermal Expansion
   - a. Thermal expansion 142
4. Free Response Questions
   - a. Free Response Questions 144

C. Thermodynamics

1. Ideal Gases
   - a. Ideal gas law 146
   - b. Kinetic theory 148
2. First Law of Thermodynamics
   - a. With pV diagrams 150
   - b. No diagrams 152
3. Second Law of Thermodynamics
   - a. Entropy 154
   - b. Heat engines 155
   - c. Carnot cycles 157
4. Free Response Questions
   - a. Free Response Questions 158

III. ELECTRICITY & MAGNETISM

A. Electrostatics

1. Coulomb's law
   - a. Force between charges 163
   - b. Electric fields 166
2. Electrostatic Potential
   - a. Calculating potential 170
   - b. Work and energy 173
   - c. Spherical and cylindrical charge distributions [C] 176
   - d. Deriving E from V [C] 178
3. Gauss's law [C]
   - a. Gauss's law 179
4. Free Response Questions
   - a.Free Response Questions 181
   - b.Free Response Questions [C] 184

B. Conductors, Capacitors, and Resistors

1. Conductors
    - a. Charge distribution 186
    - b. Electric fields 188
    - c. Electric potential 189
2. Capacitors
    - a. Capacitance 190
    - b. Electric fields in capacitors 192
    - c. Energy in a capacitor 193
    - d. Spherical and cylindrical capacitors [C] 184
3. Resistors
    - a. Resistivity 195
4. Dielectrics [C]
    - a. Dielectrics 197
5. Free Response Questions
    - a. Free Response Questions 198
    - b. Free Response Questions [C] 201

C. Electric Circuits

1. Current
    - a. Internal resistance 202
    - b. Current density and drift velocity [C] 203
2. Resistor Only Circuits
    - a. Equivalent resistance 204
    - b. Currents and ohm's law 206
3. Capacitors in Circuits
    - a. Equivalent capacitance 211
    - b. Charge stored on a capacitor 213
4. Energy and Power
    - a. Power dissipated by a resistor 215
    - b. Energy stored on a capacitor 219
5. RC Circuits [C]
    - a. Charging and discharging RC Circuits 220
6. Free Response Questions
    - a. Free Resonse Questions 221
    - b. Free Response Questions [C] 227

D. Magnetostatics

1. Force on a Moving Charge
    - a. Force on a moving point charge 229
    - b. Cyclotron equation 232
2. Current Carrying Wires
    - a. Force on a long straight wire 233
    - b. Field from a long straight wire 236
3. Biot-Savart and Ampere's Laws [C]
    - a. The Biot-Savart Law 240
    - b. Ampere's Law 241
4. Free Response Questions
    - a. Free Response Questions 242
    - b. Free Response Questions [C] 249

E. Electromagnetism

1. Magnetic Flux
    - a. Flux through a loop 251
2. Electromagnetic Induction
    - a. Induced EMF 253
    - b. Induced current 256
    - c. Lenz's law 259

3. Inductance [C]
a. RL circuits 261
b. LC circuits 262
4. Maxwell's Equations [C]
a. Maxwell's equations 263
5. Free Response Questions
a. Free Response Questions 264
b. Free Response Questions [C] 268

IV. WAVES AND OPTICS [B]

A. Wave Motion
1. Properties of Waves
a. Standing waves 269
b. Traveling waves 271
c. Electromagnetic waves 275
2. Wave Phenomena
a. Doppler shift 277
b. Superposition 279
3. Free Response Questions
a. Free Response Questions 281

B. Physical Optics
1. Diffraction
a. Diffraction 283
2. Interference
a. Interference 285
3. Free Response Questions
a. Free Response Questions 287

C. Geometric Optics
1. Reflection and Refraction
a. Reflection 290
b. Refraction 292
c. Total internal refection 297
2. Mirrors
a. Planar 299
b. Convex 301
c. Concave 302
3. Lenses
a. Converging 304
b. Diverging 308
4. Free Response Questions
a. Free Response Questions 309

V. ATOMIC AND NUCLEAR PHYSICS [B]

A. Atomic Physics and Quantum Effects
1. Wave/Particle Duality
a. Wave-particle duality 313
b. Plank's formula 314
c. DeBroglie wavelength 315
d. Photoelectric effect 317
2. Atomic Structure
a. Rutherford's model 320
b. The Bohr atom 321
c. Atomic spectra 322

3. Free Response Questions
a. Free Response Questions 325

B. Nuclear Physics
1. Nuclear Reactions
a. Isotopes, Radiation and Transmutation 329
b. Fission and fusion 331
2. Mass-Energy Equivalence
a. E = mc^2 333
3. Half-life
a. Half-life 334
4. Free Response Questions
a. Free Response Questions 337

VI. LAB 339

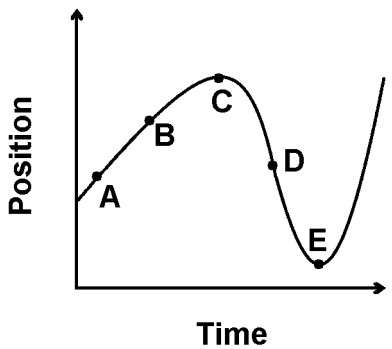

Base your answers to questions **8** through **10** on the position versus time graph below which shows the motion of a particle on a straight line.

8. At which of the labeled points is the magnitude of the velocity greatest?
   (A) *A*
   (B) *B*
   (C) *C*
   (D) *D*
   (E) *E*

9. At which of the labeled points is the velocity zero?
   (A) *B* only
   (B) *E* only
   (C) *D* only
   (D) *C* and *D*
   (E) *C* and *E*

10. At which of the labeled points is the magnitude of the acceleration greatest?
   (A) *A*
   (B) *B*
   (C) *C*
   (D) *D*
   (E) *E*

---

533. An object undergoes constant acceleration. Initially at rest, the object travels 5 m in 1s. What additional distance will be covered in the next second?
   (A) 5 m
   (B) 10 m
   (C) 15 m
   (D) 20 m
   (E) 25 m

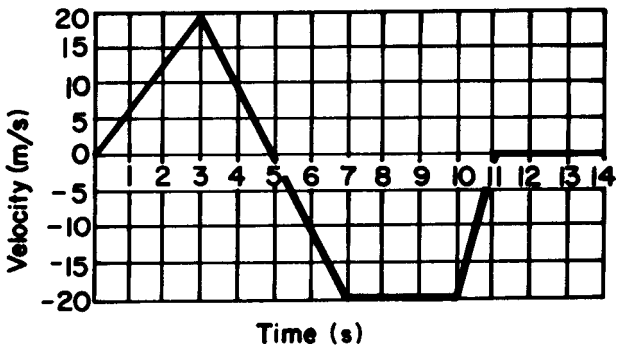

Base your answers to questions **99** and **100** on the graph below which shows the velocity *versus* time for an object moving in a straight line

99. At what time after $t = 0$ does the object again pass through its initial position?
   (A) 3 s
   (B) 5 s
   (C) 7 s
   (D) 9 s
   (E) 10 s

100. During which interval does the particle have the same average acceleration as 12 s < t < 14 s?
   (A) 9 s < t < 11 s
   (B) 2 s < t < 5 s
   (C) 0 s < t < 3 s
   (D) 3 s < t < 7 s
   (E) 5 s < t < 11 s

473.

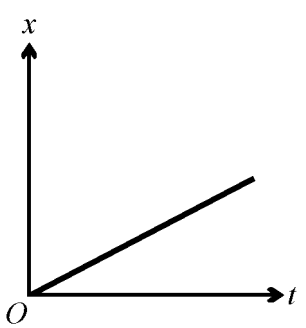

The displacement x of an object moving in one dimension is shown above as a function of time t. The acceleration of this object must be
   (A) zero
   (B) constant and positive
   (C) constant and negative
   (D) increasing
   (E) decreasing

1122. An object is fired with an initial velocity v_0 at an initial angle θ_0 with the horizontal. Which of the following pairs of graphs below best represents the horizontal components of the velocity, v, and acceleration, a, of the projectile as functions of time?

(A)
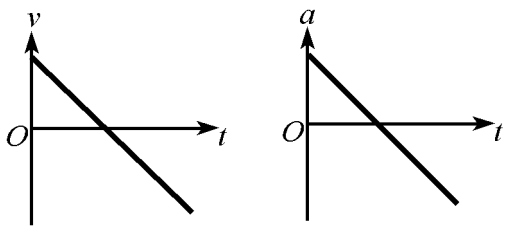

(B)
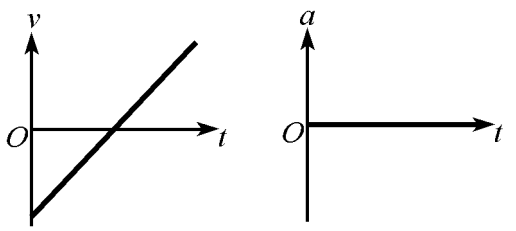

(C)
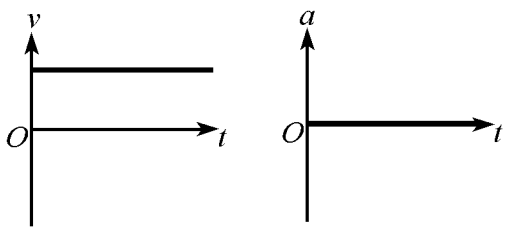

(D)
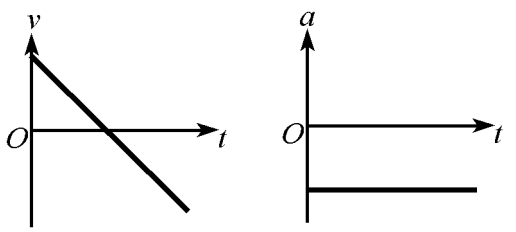

(E) none of the above

1270. A baseball player throws a ball horizontally. Which statement best describes the ball's motion after it is thrown? [Neglect the effect of friction.]

(A) Its vertical speed remains the same, and its horizontal speed increases.
(B) Its vertical speed remains the same, and its horizontal speed remains the same.
(C) Its vertical speed increases, and its horizontal speed increases.
(D) Its vertical speed increases, and its horizontal speed remains the same.
(E) Its vertical speed increases and its horizontal speed decreases.

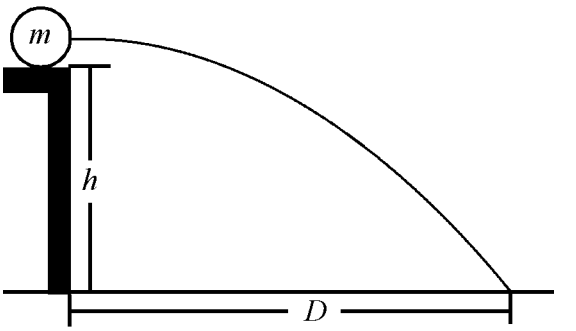

Base your answers to questions **1404** through **1406** on the following diagram, in which a ball of mass m is rolled horizontally off a table of height h and lands a distance D from the edge of the table.

1404. How much time elapses between the time the ball leaves the edge of the table to when hits the ground?

(A) hD
(B) h/D
(C) hD/g
(D) $2h/g$
(E) $\sqrt{(2h/g)}$

1405. What is the initial horizontal velocity of the ball?

(A) $\frac{D}{\sqrt{(2h/g)}}$
(B) $D\sqrt{(2h/g)}$
(C) $2Dh/g$
(D) Dhg
(E) $\frac{g}{Dh}$

1406. If the initial horizontal velocity of the ball is represented as the quantity v, what is the kinetic energy of the ball right before it hits the ground?

(A) mgh
(B) $\frac{mv^2}{2}$
(C) $\frac{mv^2-2mgh}{2}$
(D) $\frac{mv^2+2mgh}{2}$
(E) $\frac{2mgh-mv^2}{2}$

1773. Rocky the Flying Squirrel is carrying a nut of mass 0.5 kg while flying horizontally at a height of 15 m above the ground at a speed of 12 m/s. Bullwinkle is eagerly awaiting the delivery of the nut on the ground. Rocky releases the nut as he is directly above Bullwinkle. How far from Bullwinkle will the nut land if Bullwinkle does not move?

(A) $3\sqrt{2}$
(B) $3\sqrt{3}$
(C) $6\sqrt{2}$
(D) $6\sqrt{3}$
(E) $12\sqrt{3}$

© EDUWARE 2004

283. A cube 0.4 m on each side and mass of 48 kg floats in water. What fraction of the cube's volume is above the surface of the water?
(A) $\frac{1}{4}$ (D) $\frac{2}{3}$
(B) $\frac{1}{3}$ (E) $\frac{3}{4}$
(C) $\frac{1}{2}$

284. A cube 0.2 m on each side floats in water. If 80% of the cube is submerged, what is the mass of the cube?
(A) 1.6 kg **(D) 6.4 kg**
(B) 4.0 kg (E) 10.0 kg
(C) 6.25 kg

285. A clay ball has density *D* and volume *V*. It is completely immersed in a fluid with density *r*. Given that *D* > *r*, what is the magnitude of the balls initial downward acceleration?
(A) $\frac{r}{D}g$ (D) $(1+\frac{r}{D})g$
(B) $(\frac{D}{r}-1)g$ (E) $(1+\frac{D}{r})g$
(C) $(1-\frac{r}{D})g$

286.

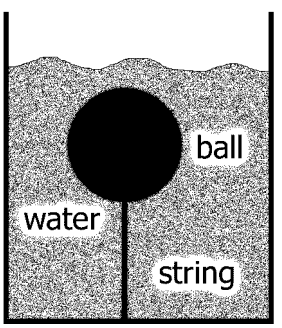

The figure above shows a ball of specific gravity 0.8 and volume of .010 m^3 attached to a string, the other end of which is fastened to the bottom of a tank. When the tank is filled with water, what is the tension in the string?
(A) 10 N (D) 60 N
(B) 20 N (E) 80 N
(C) 40 N

287. An object of specific gravity 4 weighs 50 N less while completely submerged in water than it does in air. What is the actual weight of this object?
(A) 100 N (D) 1000 N
(B) 200 N (E) 2000 N
(C) 400 N

288. An object that weighs 800 N in air weighs 200 N less in water. What is the specific gravity of this object?
(A) $\frac{1}{4}$ (D) 3
(B) $\frac{3}{4}$ (E) 4
(C) $\frac{4}{3}$

973. An object with a volume 2×10^{-2} m^3 floats in a tank of water with 70% of its volume exposed. The weight of this object is
(A) 3 N. (D) 30 N.
(B) 6 N. **(E) 60 N.**
(C) 12 N.

Base your answers to questions **1858** and **1859** on the information below.

A uniform block of weight 24 N is placed in a fluid-filled cylindrical tank of depth 10m. The ratio of density of the box to the density of the fluid is 2/3.

1858. What occurs when the block is released?
(A) The block will sink until it hits the bottom the tank.
(B) The block will sink until the bottom of the block is 2 meters above the bottom of the tank.
(C) The block will float with 3/5 of it submerged.
(D) The block will float with a 2/3 of it submerged.
(E) the block with float with 1/3 of it submerged.

1859. What is the mass, if any, of the portion of the block not submerged in the fluid?
(A) 0 kg (D) 8 kg
(B) 0.8 kg (E) 16 kg
(C) 1.6 kg

1860. An object is dropped in water and sinks to the bottom. It the magnitude of its acceleration is 8.16 m/s^2. The density of the object is most nearly
(A) 3,200 kg/m^3 **(D) 6,000 kg/m^3**
(B) 4,800 kg/m^3 (E) 6,188 kg/m^3
(C) 5,600 kg/m^3

1865. A piston with a height 5 m, a mass 4 kg, and a cross sectional area of 0.5 m^2 is released from rest from at the bottom of a tank with a liquid density of 2 kg/m^3. What is its initial upward acceleration?
(A) 2.5 m/s^2 (D) 10 m/s^2
(B) 5 m/s^2 (E) 12.5 m/s^2
(C) 7.5 m/s^2

1866. A metal cylinder is released from rest at the bottom of fluid filled tank. It has an initial upward acceleration of *a*. If the volume of the cylinder is halved, and the density of the fluid is doubled what will the new upward acceleration be? (assume the buoyant force > than the force of gravity on the cylinder)
(A) *a*/4 (D) 2*a*
(B) *a*/2 (E) 4*a*
(C) *a*

© EDUWARE 2004

62.

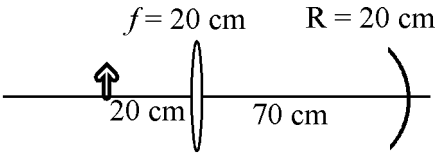

The diagram below shows an object 20 cm to the left of a lens with focal length of 20 cm, and a mirror that is a section of a sphere of radius 20 cm and located 70 cm to the right of the lens.

Light passes through the lens, reflects off the mirror, and back through the lens. Where is the final image of the object?

(A) 30 m right of the lens
(B) 60 m right of the lens
(C) 60 m left of the lens
(D) 30 m left of the lens
(E) No image will be formed.

152.

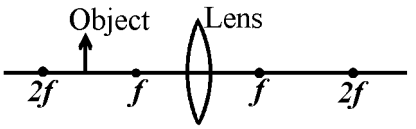

An object is placed as shown in the figure above. The lens in the diagram has a focal length *f*. As compared to the object, the image formed by the lens is

(A) upright and larger.
(B) upright and the smaller.
(C) inverted and larger.
(D) inverted and the same size.
(E) inverted and smaller.

192. An object is placed 0.30 meter from a lens whose focal length is +0.15 meter. The image is

(A) inverted, real and 0.30 meter from the lens on the opposite side from the object.
(B) upright, virtual, and .30 meter from the lens on the opposite side from the object.
(C) upright, real, and 0.10 meter from the lens on the same side as the object.
(D) upright, virtual, and 0.10 meter from the lens on the same side as the object.
(E) inverted, real and 0.10 meter from the lens on the same side as the object.

470. A 10 centimeter tall object is placed 20 cm from a lens. The image formed is inverted an 2.0 centimeters tall. The focal length of the lens is most nearly

(A) 4 cm
(B) 5 cm
(C) 8 cm
(D) 10 cm
(E) 20 cm

337.

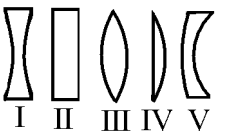

The set of lenses shown below.

Which of the lenses, when placed in air, will cause parallel rays of light to converge?

(A) I and III only
(B) II, III and I only
(C) III and IV only
(D) I, II, and V only
(E) I and V only

392. If the object distance for a converging thin lens is less than the focal length of the lens, the image is necessarily

(A) virtual and erect
(B) located inside the focal point
(C) larger than the object
(D) real and inverted
(E) smaller than the object

469. An object is placed 2.0 centimeters from a thin converging lens with a focal length of 6.0 centimeters. The image is

(A) virtual and 3.0 cm from the lens.
(B) virtual and 6.0 cm from the lens.
(C) real and 1.5 cm from the lens.
(D) real and 3.0 cm from the lens.
(E) real and 6.0 cm from the lens.

471. An object is placed near a converging lens that has a focal length of *f*. At what distance should the object placed so that the image is the same height as the object?

(A) $\frac{1}{2}f$
(B) f
(C) $2f$
(D) $4f$
(E) infinity

472. Which of the following statements is true concerning the image made from a simple magnifying glass?

(A) It is always further from the lens than the object.
(B) It is always further from the lens than the focal point.
(C) It is always closer to the lens than the focal point.
(D) It is always inverted.
(E) It is always real.

527. Which of the following sorts of images cannot be made by a single converging lens?

I. virtual and inverted
II. real and upright
III. real and inverted

(A) I only
(B) II only
(C) I and II only
(D) I and III only
(E) I, II, and III

© EDUWARE 2004